Theory 1
Prof. Janello

Worksheet: Intervals 1

Name the interval for each pair of notes.

1.

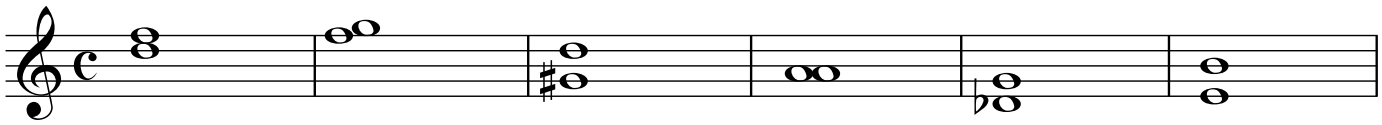

2.

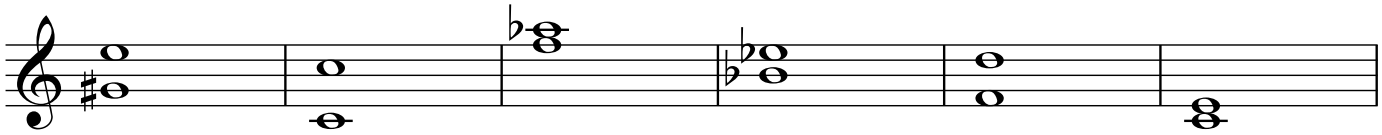

3.

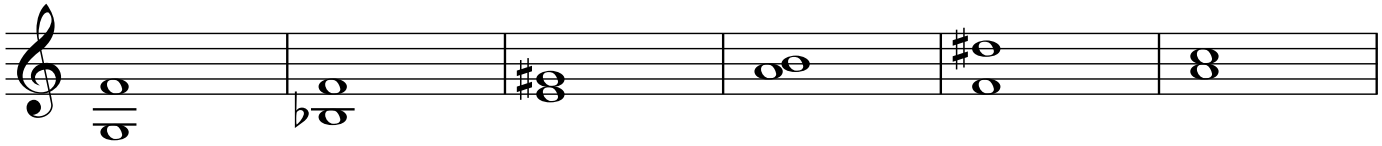

4.

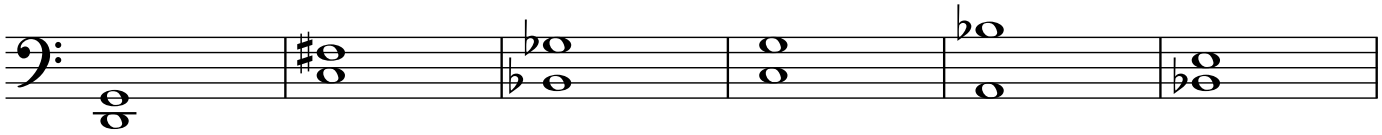

5.

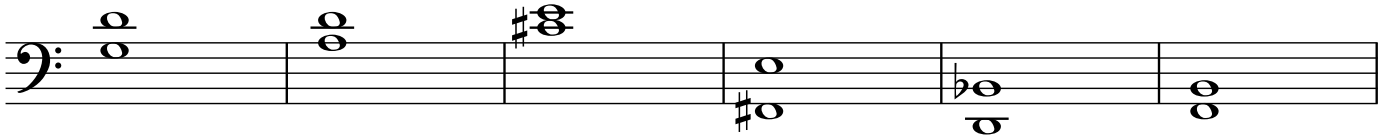

6.

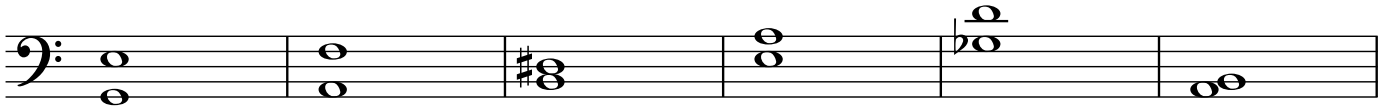

7.

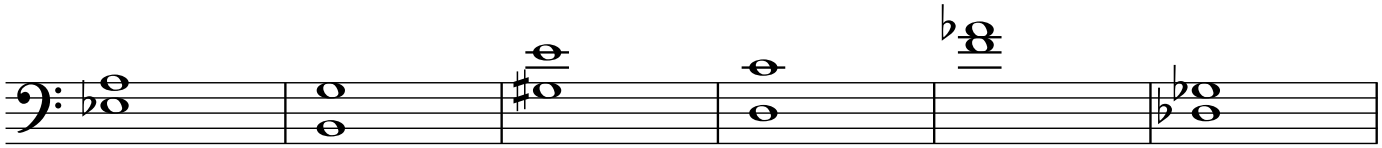

8.

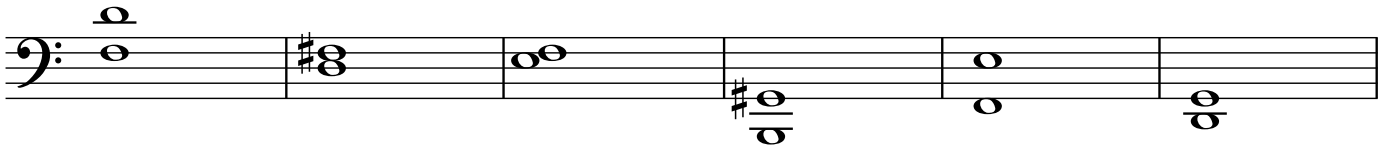

9.

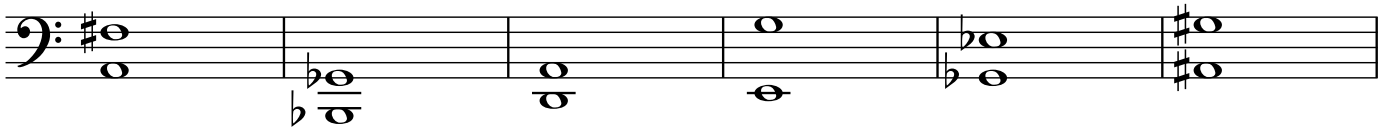